Name: _____

Number Sense: Lady bug spots

Directions: Draw the correct number of spots on each ladybug.

Draw 5 spots.

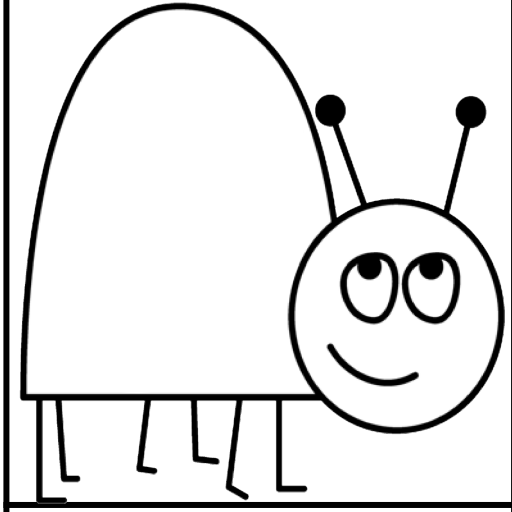

Draw 3 spots.

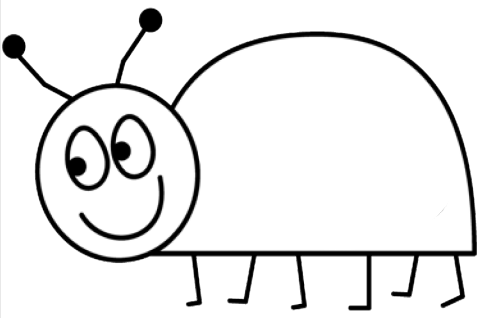

Draw 6 spots.

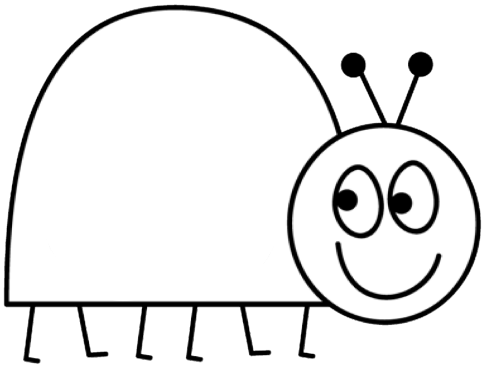

Draw 4 spots.

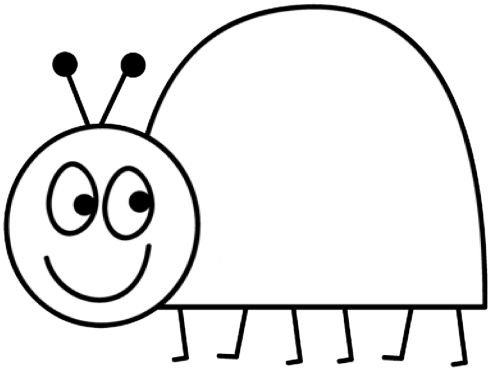

Draw 7 spots.

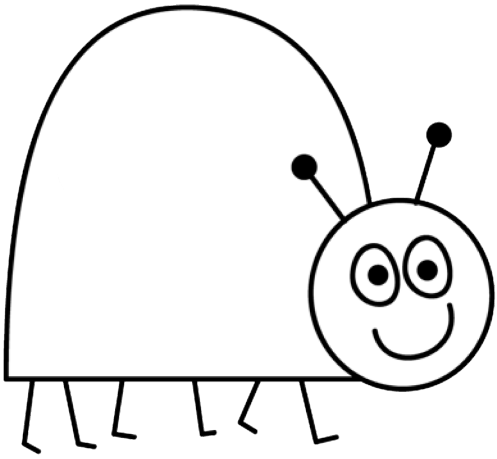

Draw 2 spots.

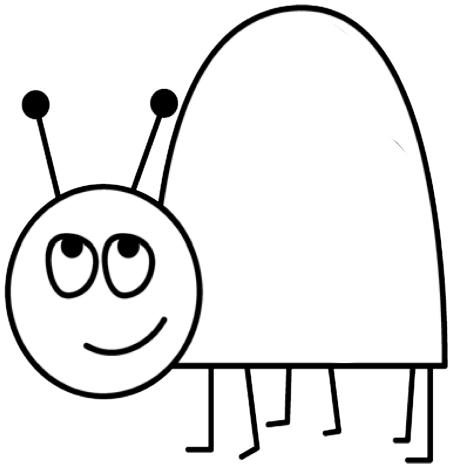

Draw 9 spots.

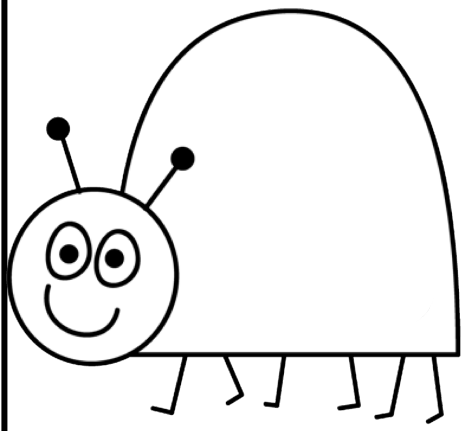

Draw 10 spots.

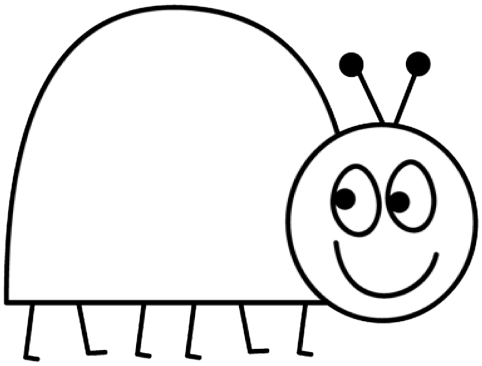

Draw 8 spots.

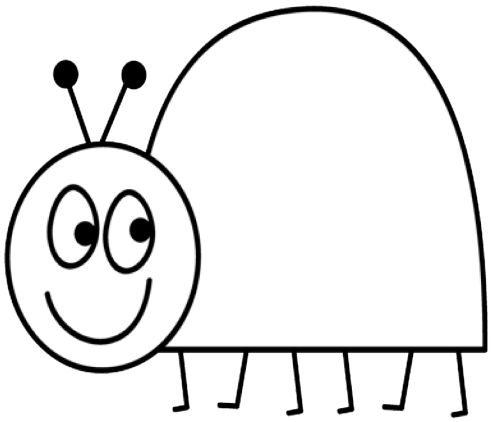

©Annie Moffatt@ The Moffatt Girls 2016